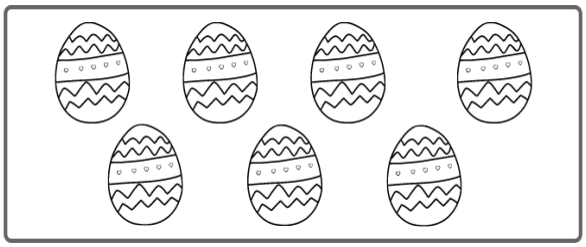

Subtract and write the answers in the box.

7 - 4 =

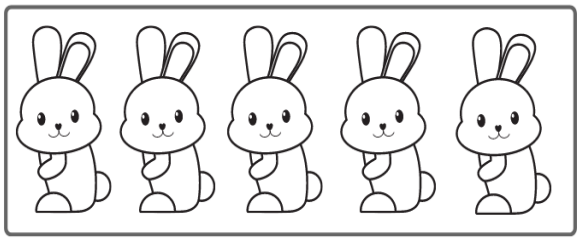

5 - 2 =

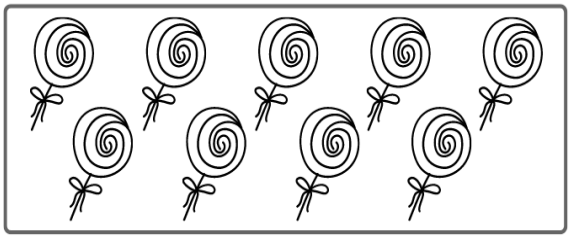

9 - 3=

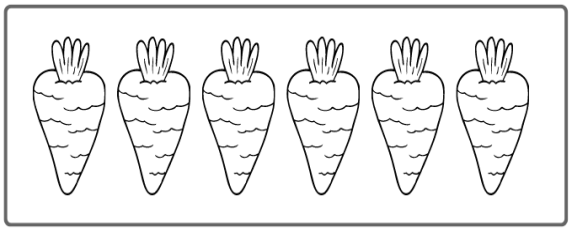

6 - 1 =

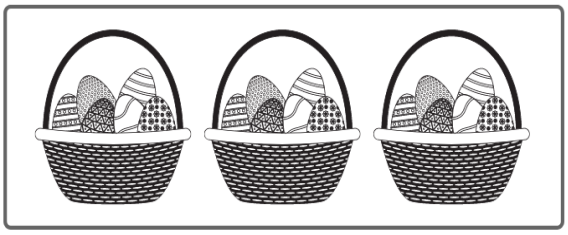

3 - 3=