Name _____ Date_____

Force and motion

Show the direction of the opposite forces in each picture by drawing arrows. Also write the name of the force used in each picture e.g. push or pull

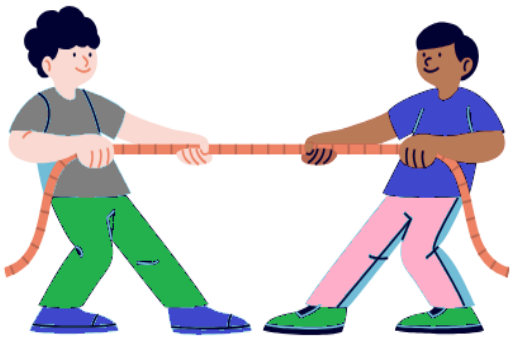 ----------	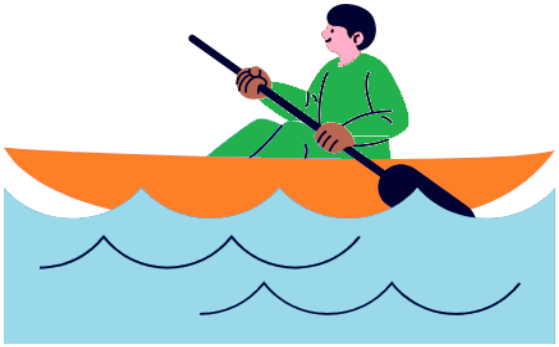 ----------
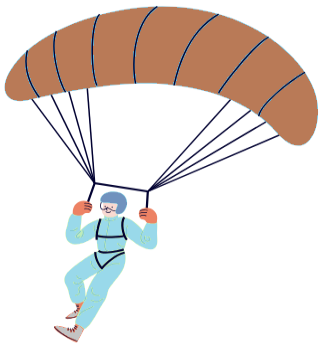 ----------	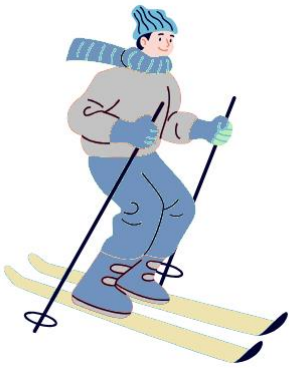 ----------