Pre-number concepts:

Bigger and Smaller

Observe the set of pictures given below. Put a check mark to the correct picture.

Which is bigger? 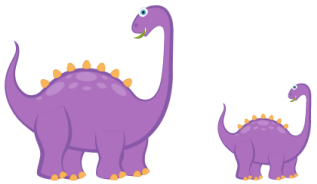	Which is bigger? 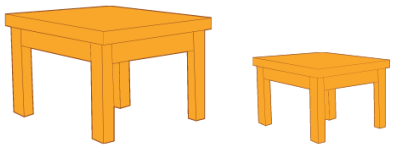
Which is smaller? 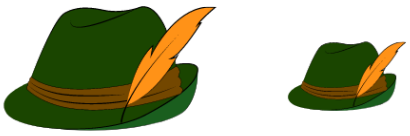	Which is bigger? 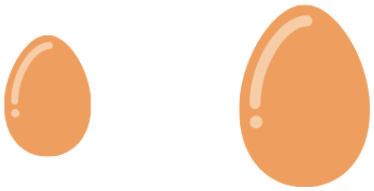
Which is smaller? 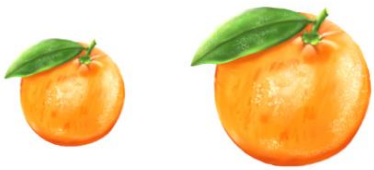	Which is bigger? 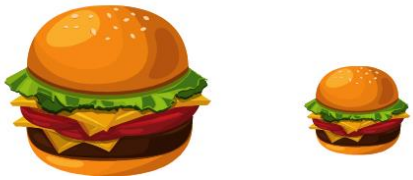
Which is smaller? 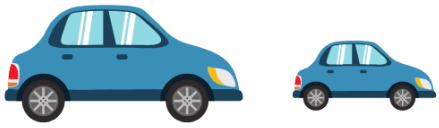	Which is smaller? 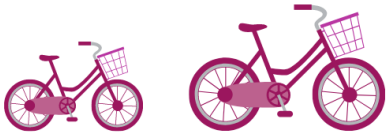