Cross out the correct number of circles after subtracting.

5 - 2 = _____	○ ○ ○ ○ ○
3 - 2 = _____	○ ○ ○
4 - 1 = _____	○ ○ ○ ○
3 - 1 = _____	○ ○ ○
5 - 1 = _____	○ ○ ○ ○ ○
4 - 2 = _____	○ ○ ○ ○