Count shapes

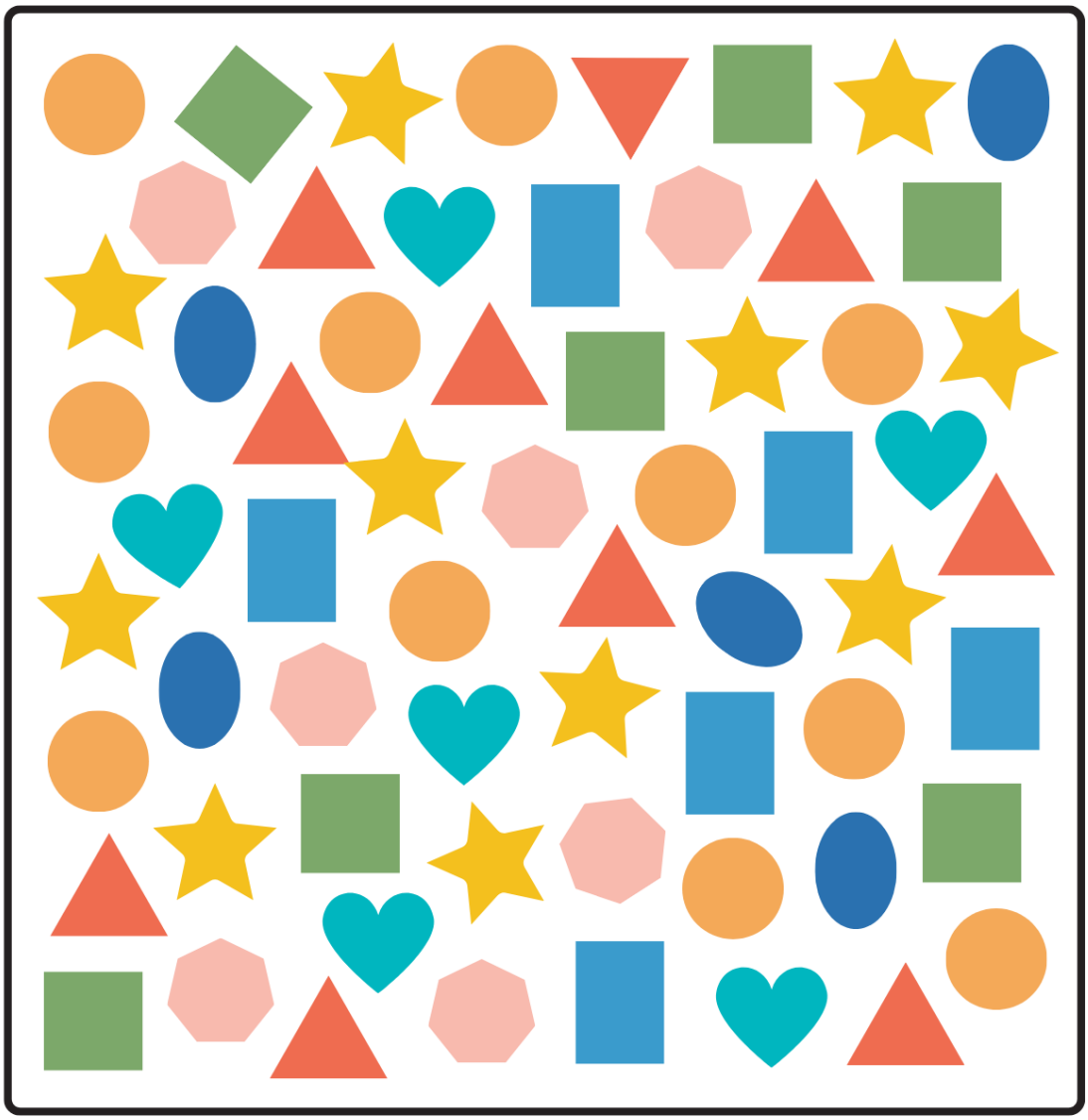

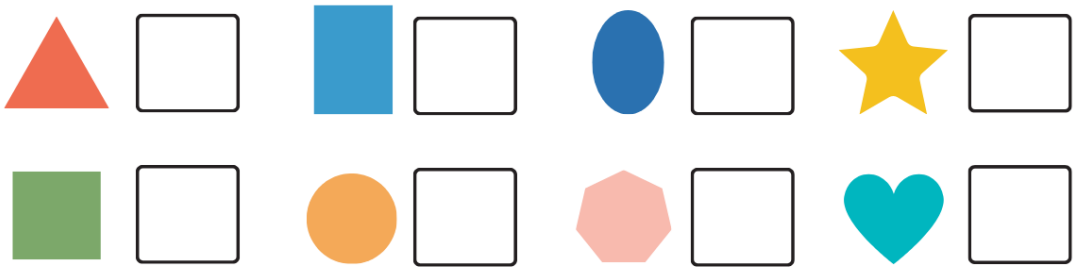

Count the shapes and write the number in the empty boxes.